EECS 16A Designing Information Devices and Systems I
Spring 2023 Discussion 6B

1. Matrix Multiplication Proof

(a) Given that matrix A is square and has linearly independent columns, which of the following are true?

i. A is full rank

ii. A has a trivial nullspace

iii. $A\vec{x} = \vec{b}$ has a unique solution for all $\vec{b}$

iv. A is invertible

v. The determinant of A is non-zero

UCB EECS 16A, Spring 2023, Discussion 6B, All Rights Reserved. This may not be publicly shared without explicit permission.

(b) Let two square matrices $M_1, M_2 \in \mathbb{R}^{2x2}$ each have linearly independent columns. Prove that $G = M_1 M_2$ also has linearly independent columns.

2. The Romulan Ruse

While scanning parts of the galaxy for alien civilization, the starship USS Enterprise NC-1701D encounters a Romulan starship that is known for advanced cloaking devices.

(a)

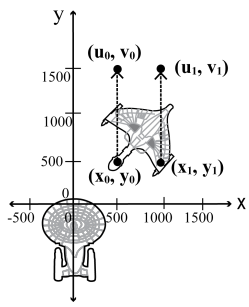

Figure 1: Figure for part (a)

The Romulan illusion technology causes a point (x_0, y_0) to transform or *map* to (u_0, v_0). Similarly, (x_1, y_1) is mapped to (u_1, v_1). Figure 1 and Table 1 show these points.

Original Point	Mapped Point
$(x_0, y_0) = (500, 500)$	$(u_0, v_0) = (500, 1500)$

Original Point	Mapped Point
$(x_1, y_1) = (1000, 500)$	$(u_1, v_1) = (1000, 1500)$

Table 1: Original and Mapped Points

Find a transformation matrix $\mathbf{A}_0$ such that

$$\begin{bmatrix} u_0 \\ v_0 \end{bmatrix} = \mathbf{A}_0 \begin{bmatrix} x_0 \\ y_0 \end{bmatrix}, \text{ and } \begin{bmatrix} u_1 \\ v_1 \end{bmatrix} = \mathbf{A}_0 \begin{bmatrix} x_1 \\ y_1 \end{bmatrix}.$$

(b)

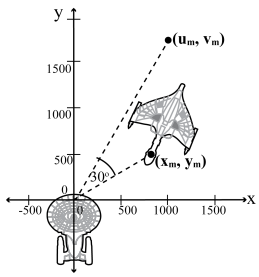

Figure 2: Figure for part (b)

In this scenario, every point on the Romulan ship (x_m, y_m) is mapped to (u_m, v_m), such that vector $\begin{bmatrix} x_m \\ y_m \end{bmatrix}$ is rotated counterclockwise by 30° and then scaled by 2 in the x- and y-directions. This transformation is shown in Figure 2.

θ	$\sin\theta$	$\cos\theta$	$\tan\theta$
0°	0	1	0
30°	$\frac{1}{2}$	$\frac{\sqrt{3}}{2}$	$\frac{1}{\sqrt{3}}$
45°	$\frac{1}{\sqrt{2}}$	$\frac{1}{\sqrt{2}}$	1
60°	$\frac{\sqrt{3}}{2}$	$\frac{1}{2}$	$\sqrt{3}$
90°	1	0	∞

Table 2: Trigononometric Table

Find a transformation matrix R such that $\begin{bmatrix} u_m \\ v_m \end{bmatrix} = \mathbf{R} \begin{bmatrix} x_m \\ y_m \end{bmatrix}$**.**

The Romulan ship has launched a probe into space and the Enterprise is trying to destroy the probe by firing a photon torpedo along a straight line from point $(0,0)$ towards the probe.

(c)

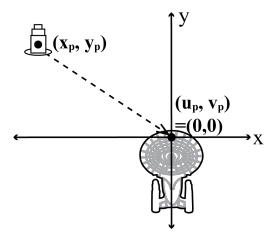

Figure 3: Figure for part (c)

The Romulan generals found a clever way to hide the probe by transforming (mapping) its position with a *cloaking* (transformation) matrix $\mathbf{A}_p$:

$$\mathbf{A}_p = \begin{bmatrix} 1 & 3 \\ 2 & 6 \end{bmatrix}.$$

They positioned the probe at (x_p, y_p) so that it maps to $(u_p, v_p) = (0,0)$, where $\begin{bmatrix} u_p \\ v_p \end{bmatrix} = \mathbf{A}_p \begin{bmatrix} x_p \\ y_p \end{bmatrix}$.
This scenario is shown in Figure 3. The initial position of the torpedo is $(0,0)$ and the torpedo cannot be fired on its initial position! Impressive trick indeed!

Find the possible positions of the probe (x_p, y_p) so that $(u_p, v_p) = (0,0)$.

(d)

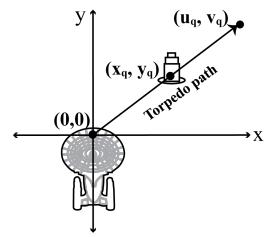

Figure 4: Figure for part (d)

It turns out the Romulan engineers were not as smart as the Enterprise engineers. Their calculations did not work out and they positioned the probe at (x_q, y_q) such that the *cloaking* (transformation) matrix, $\mathbf{A}_p$, mapped it to (u_q, v_q), where

$$\begin{bmatrix} u_q \\ v_q \end{bmatrix} = \mathbf{A}_p \begin{bmatrix} x_q \\ y_q \end{bmatrix}, \text{ and } \mathbf{A}_p = \begin{bmatrix} 1 & 3 \\ 2 & 6 \end{bmatrix}.$$

As a result, the torpedo, while traveling straight from $(0,0)$ to (u_q, v_q), hit the probe at (x_q, y_q) on the way! The scenario is shown in Figure 4. For the torpedo to hit the probe, we must have $\begin{bmatrix} u_q \\ v_q \end{bmatrix} = \lambda \begin{bmatrix} x_q \\ y_q \end{bmatrix}$, where λ is a real number.

Find the possible positions of the probe (x_q, y_q) so that $(u_q, v_q) = (\lambda x_q, \lambda y_q)$. Remember that the torpedo cannot be fired on $(0,0)$. This means that $(u_q, v_q) = (\lambda x_q, \lambda y_q)$ cannot be $(0,0)$.